Quale delle seguenti molecole è aromatica, antiaromatica o non aromatica secondo Hückel

1	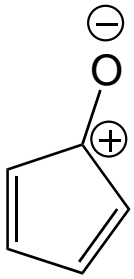	**2**	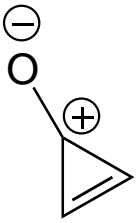
3	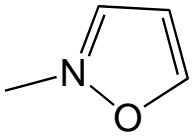	**4**	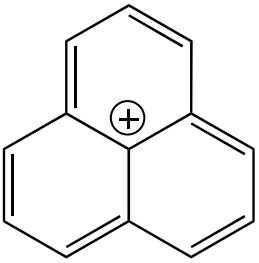
5	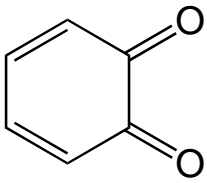	**6**	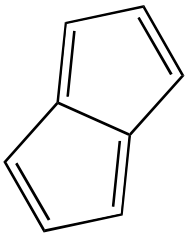
7	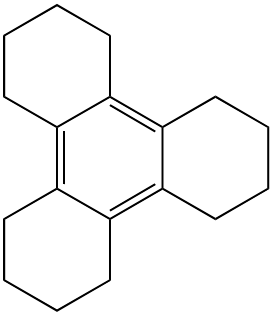		