Quale delle seguenti molecole è aromatica, antiaromatica o non aromatica secondo Hückel

1	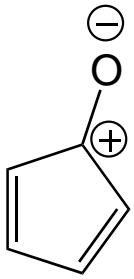 antiaromatica	**2**	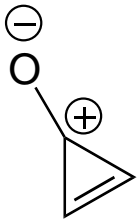 aromatica
3	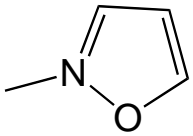 aromatica	**4**	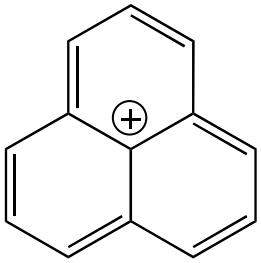 Antiaromatica
5	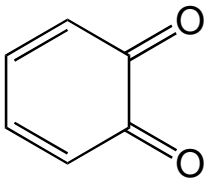 non aromatico	**6**	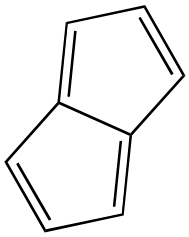 antiaromatica
7	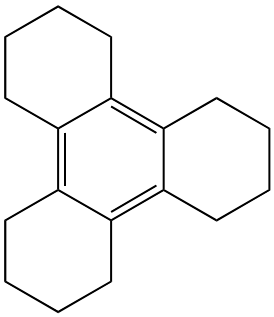 Aromatica		